What type of angle?

For each of the angles below, name the type of angle it is

Answer sheet

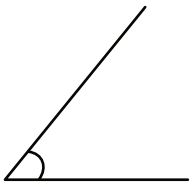

acute angle is less than 90°

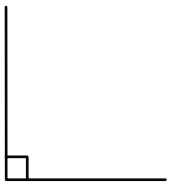

right angle is equal to 90°

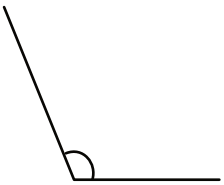

obtuse angle is greater than 90°

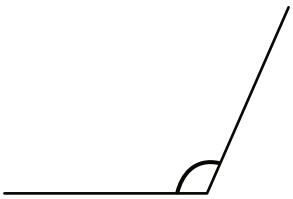

obtuse

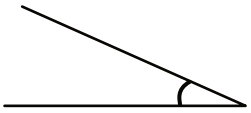

acute

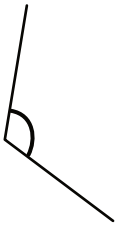

obtuse

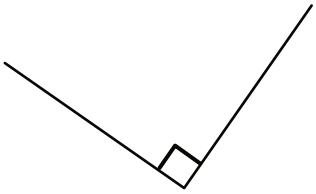

right

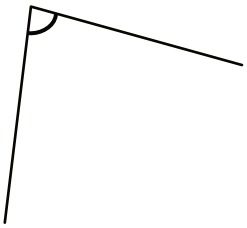

acute

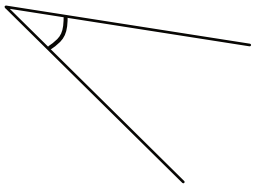

acute

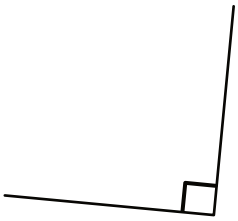

right

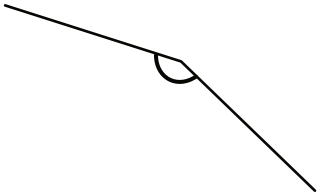

obtuse

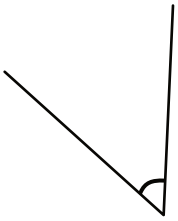

acute

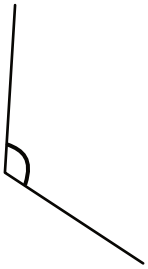

obtuse

© 2025 www.topmarks.co.uk