Name: _____ Date: _____

Fill in the table of properties by writing the correct numbers

3D shape	flat faces	edges	vertices
cube 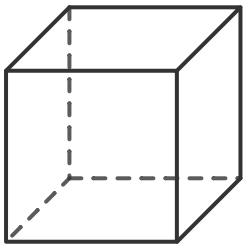			
cone 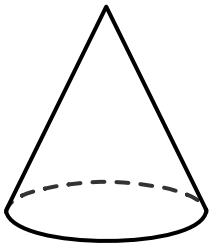			
rectangular prism 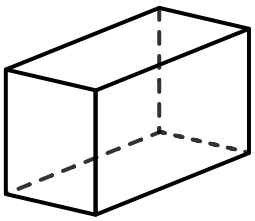			
cylinder 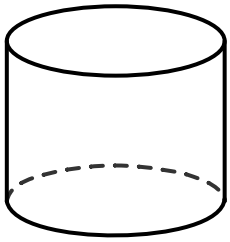			
hexagonal prism 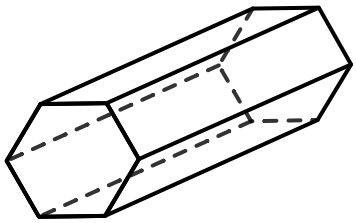			

© 2025 www.topmarks.co.uk